Monday

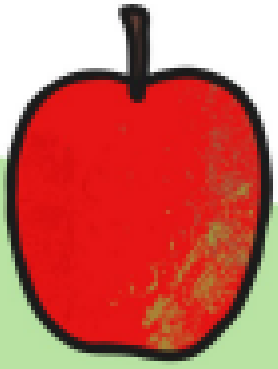

twinkl visit twinkl.com

Tuesday

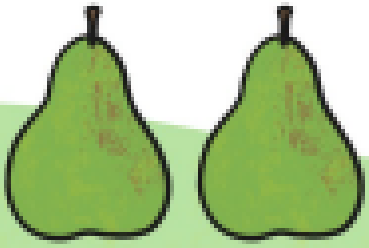

twinkl visit twinkl.com

Wednesday

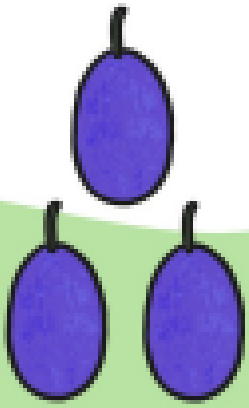

twinkl visit twinkl.com

Thursday

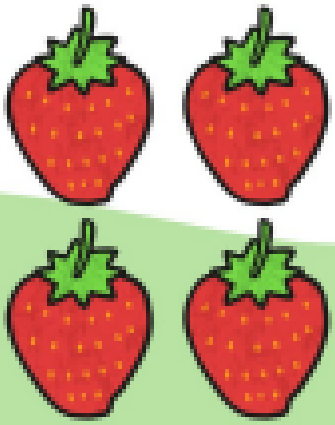

twinkl visit twinkl.com

Friday

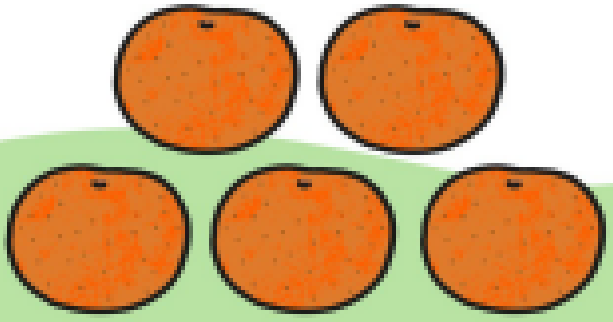

twinkl visit twinkl.com

Saturday

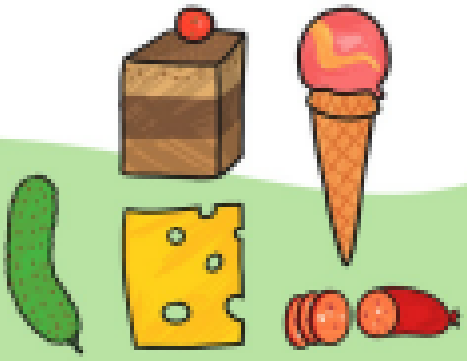

twinkl visit twinkl.com

Sunday

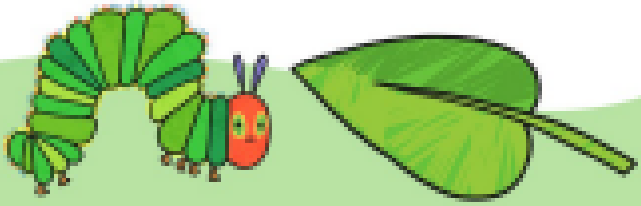

twinkl visit twinkl.com

Tuesday

Look at the different days of the week and the items that the caterpillar ate on each day. Can you count how many things he ate altogether on:

Monday + Thursday=

Tuesday + Wednesday=

Friday + Monday=

Wednesday + Friday=

Monday + Wednesday=

Thursday+ Friday=

Tuesday + Friday=

Wednesday

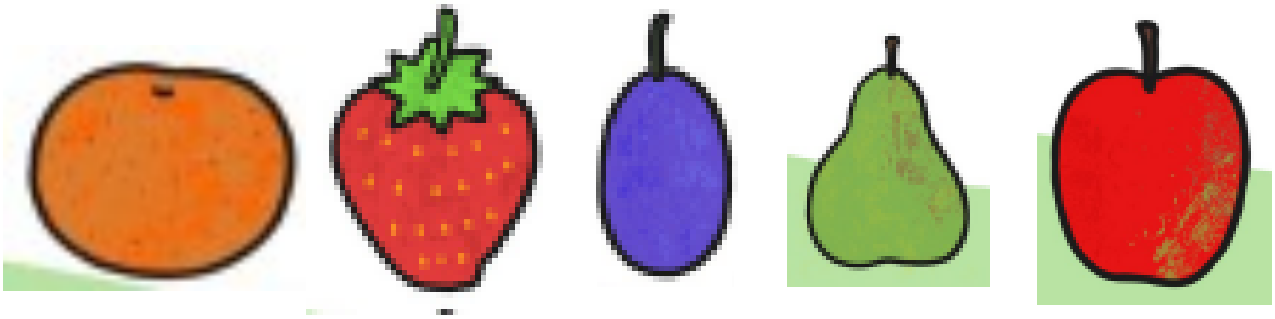

Can you use the different pieces of fruit to make repeating patterns? Can you make a repeating pattern using 3 pieces?

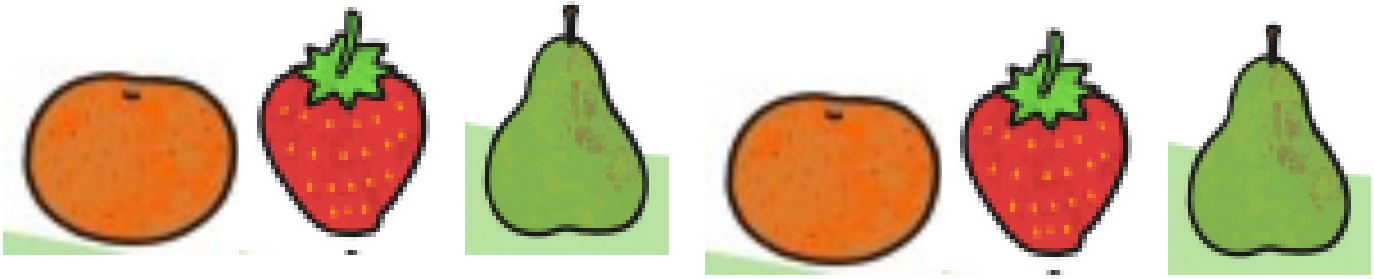

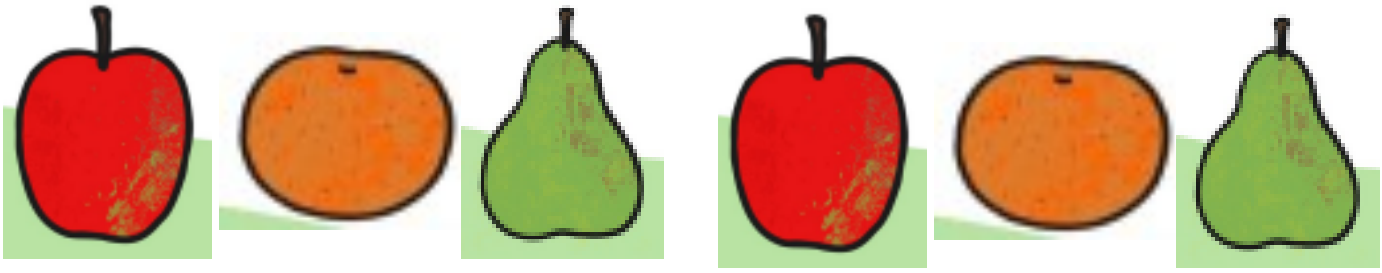

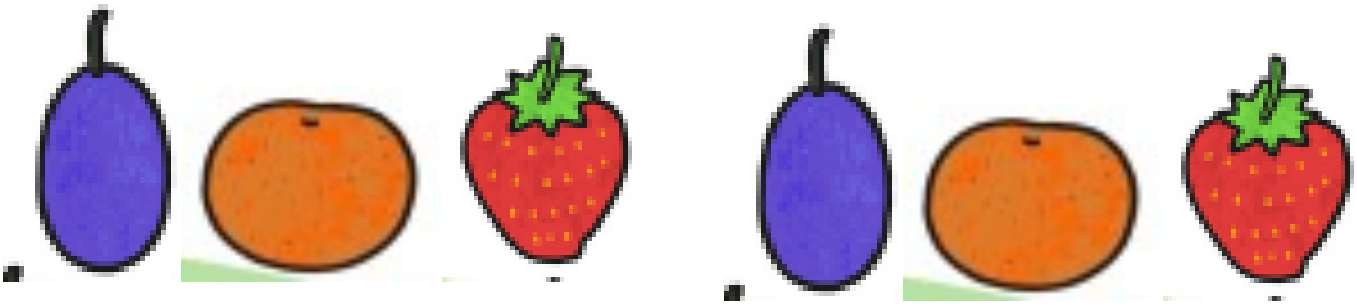

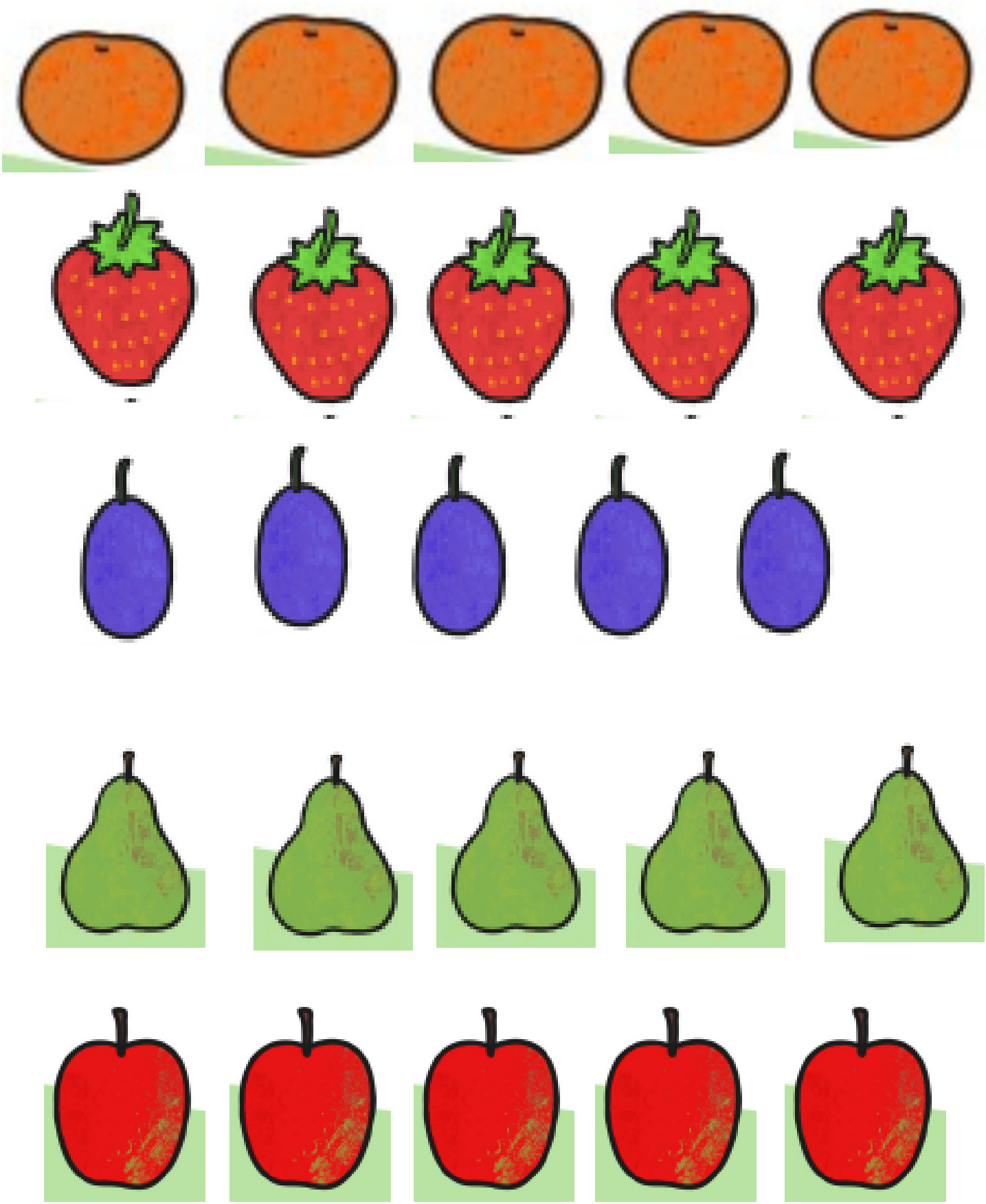

Examples:

Thursday

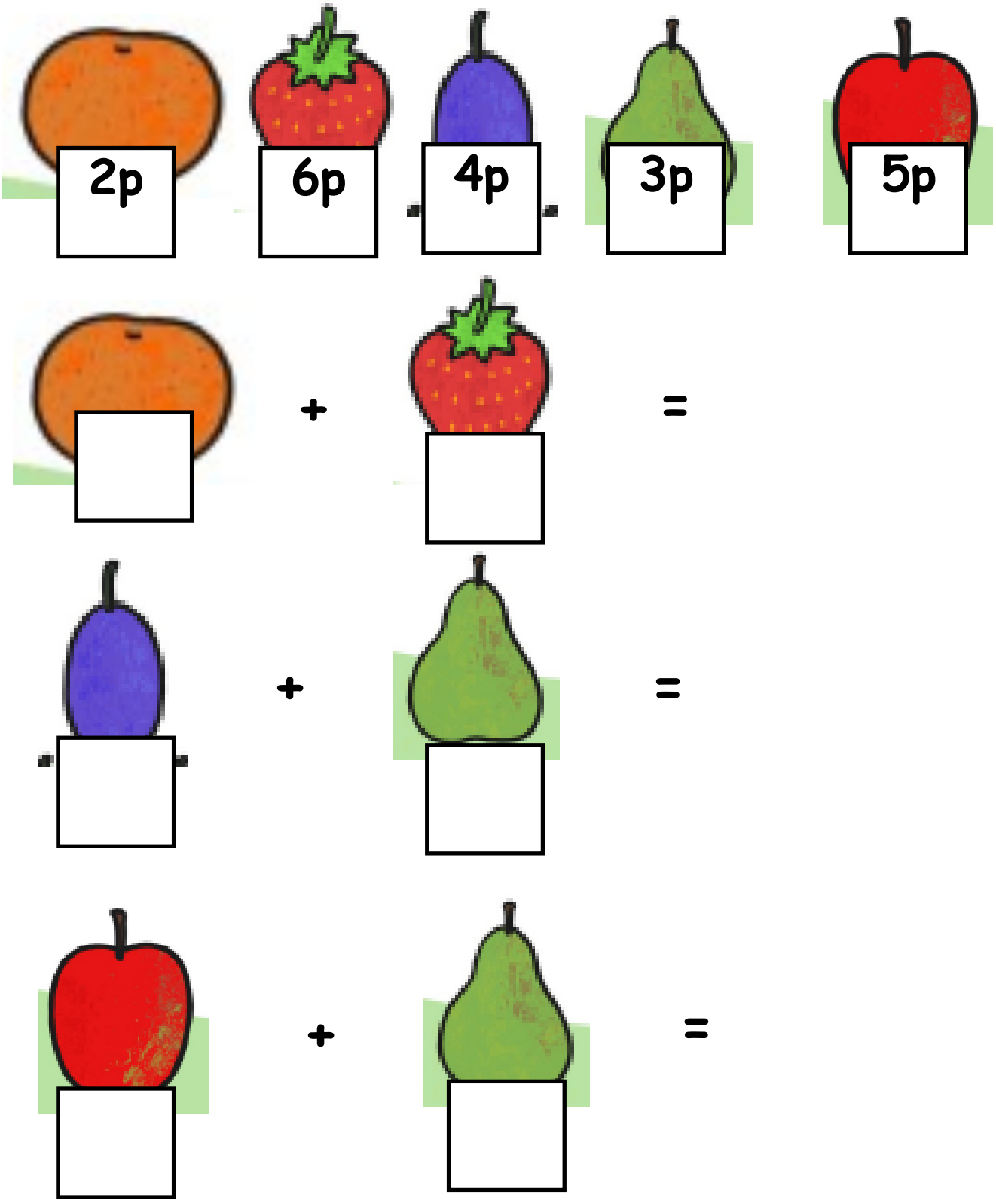

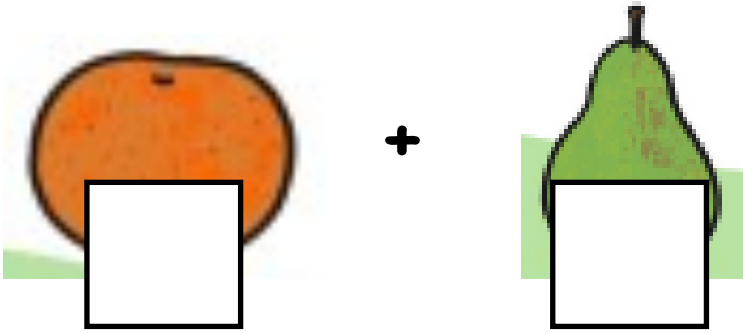

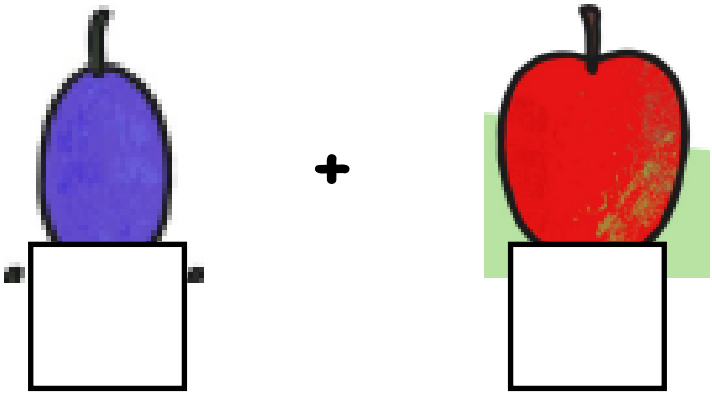

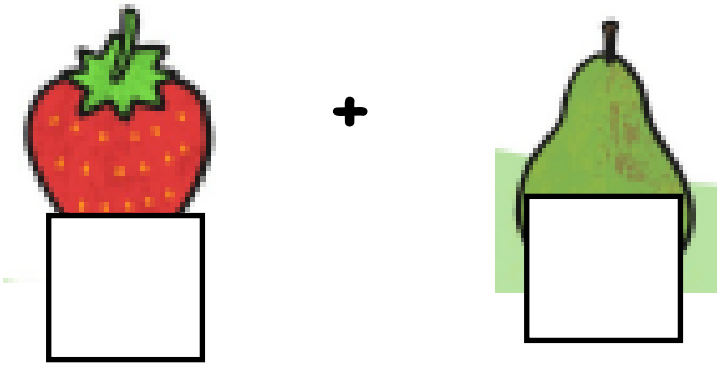

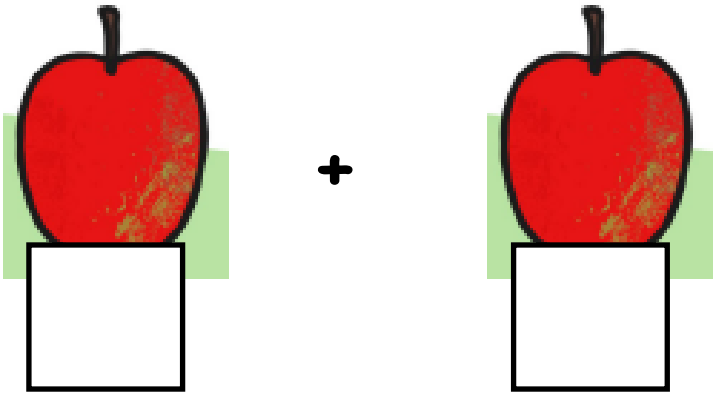

Look at the prices of the different pieces of fruit. Can you find out how much the caterpillar would spend if he bought these items:

Friday

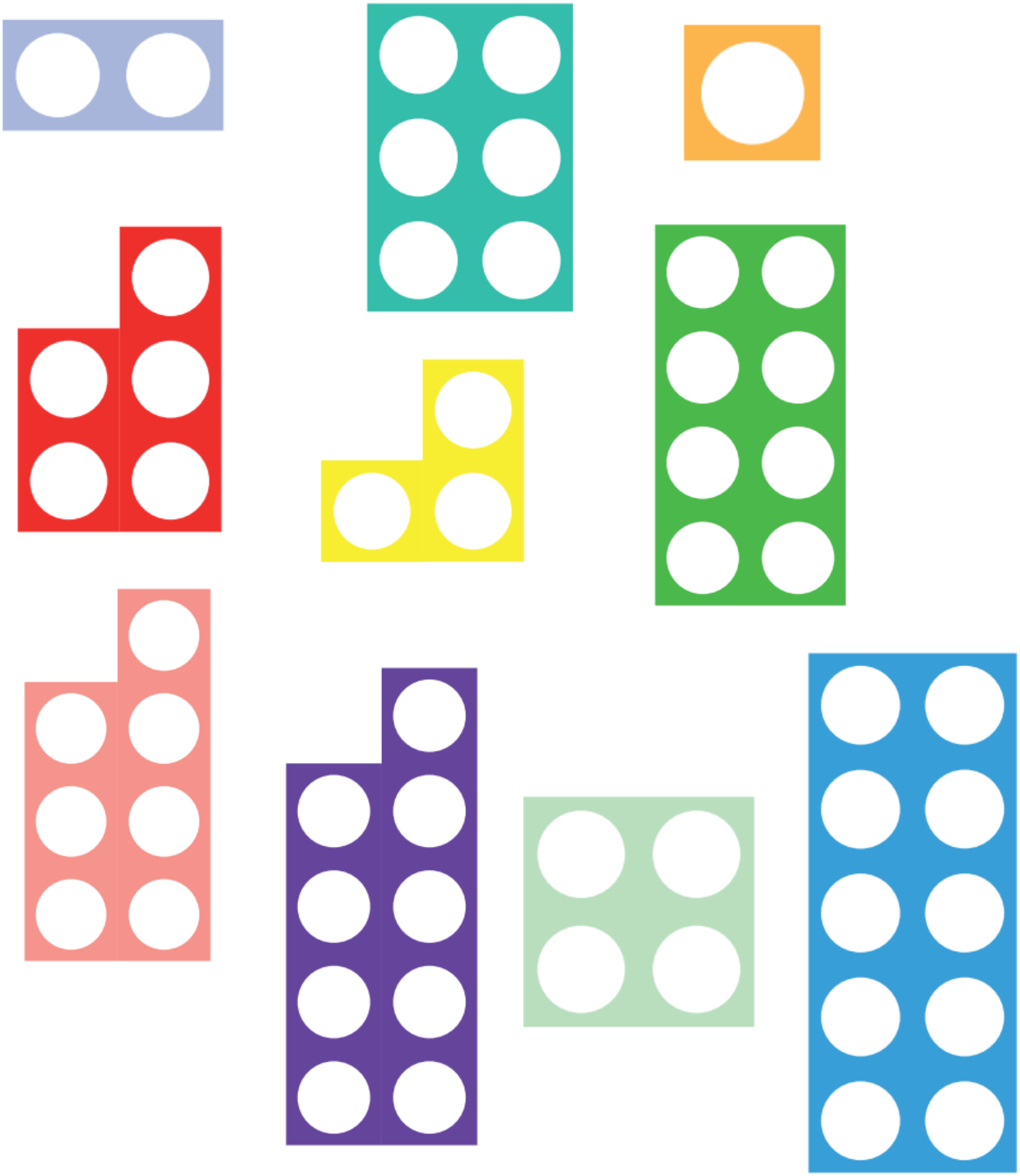

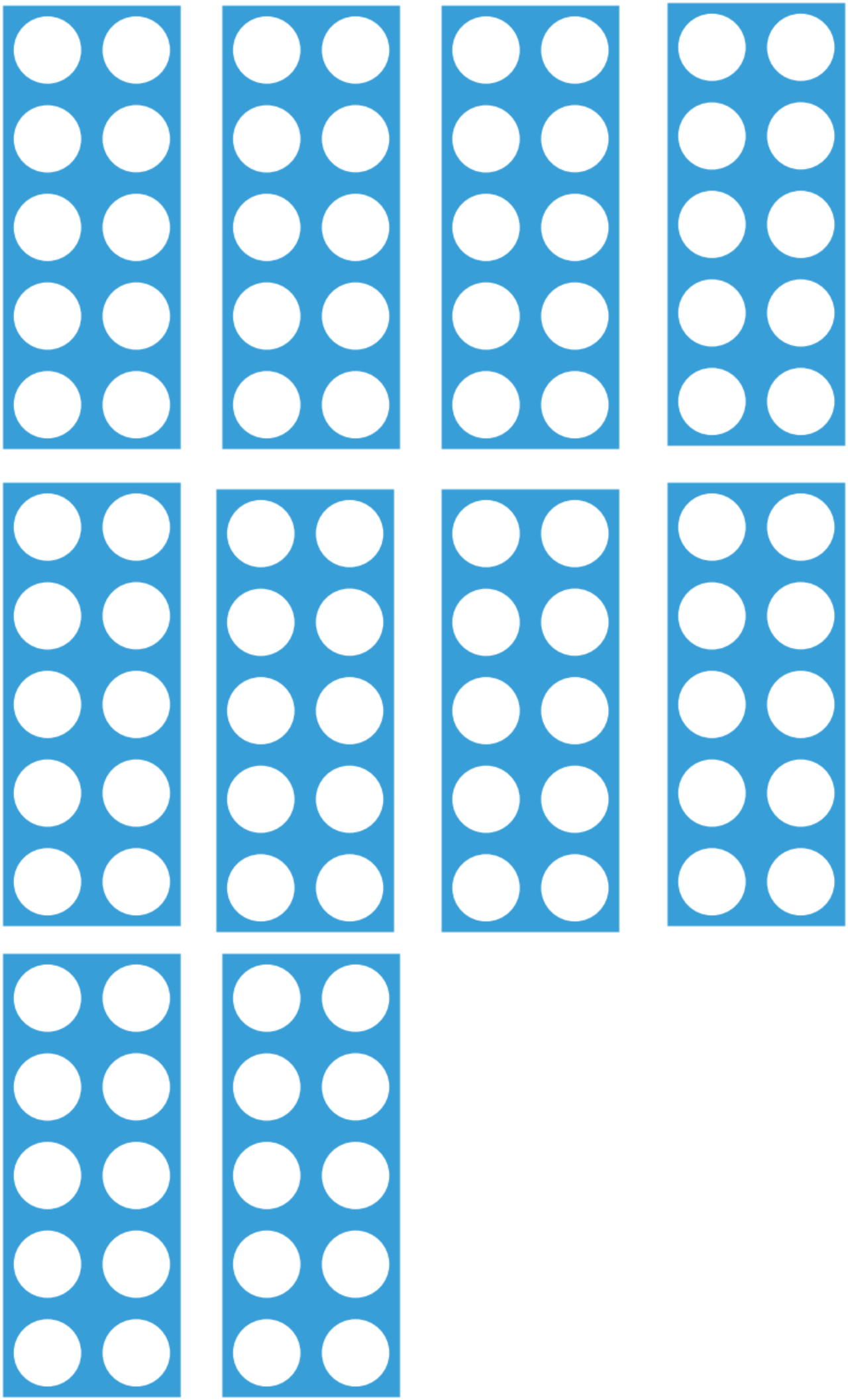

Look at the different Numicon pieces. Can you use the pieces to make the numbers 11-19?