Reception Resources

Wk beg 29.6.20

Under the sea

Monday 29th June 2020

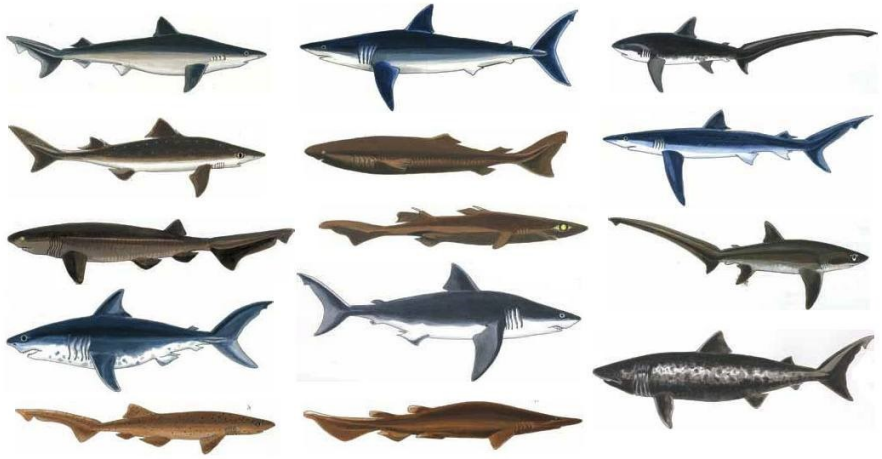

Can you write a list of some of the different types of shark?

Monday 29th June 2020

Can you look to see how many fish the shark wants to eat and then cross that many out? How many are left?

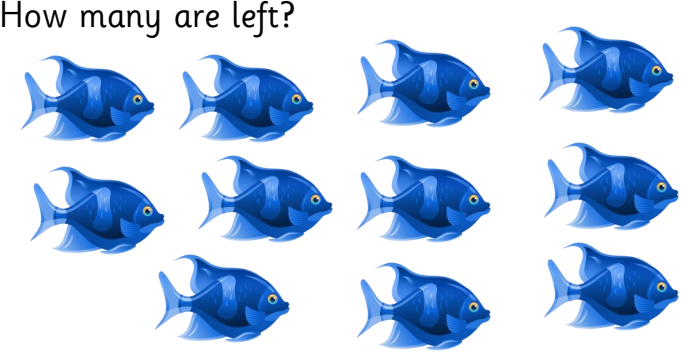

☐ - 5= ☐

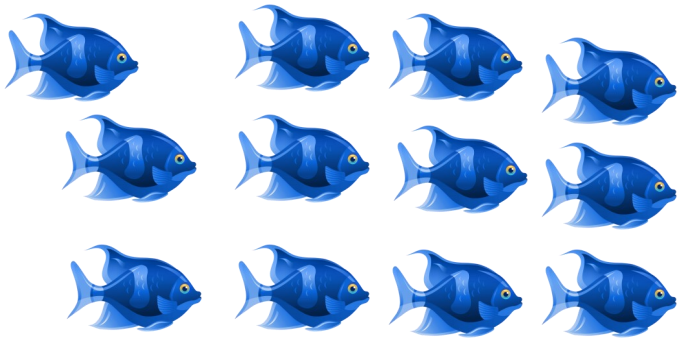

☐ - 4= ☐

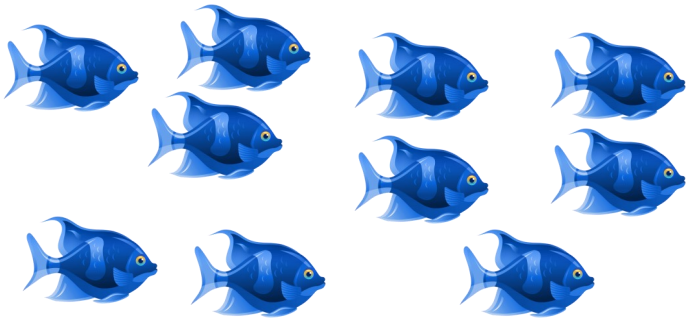

☐ - 2= ☐

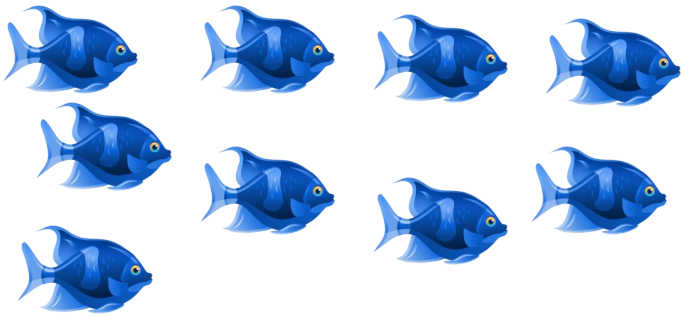

☐ - 3= ☐

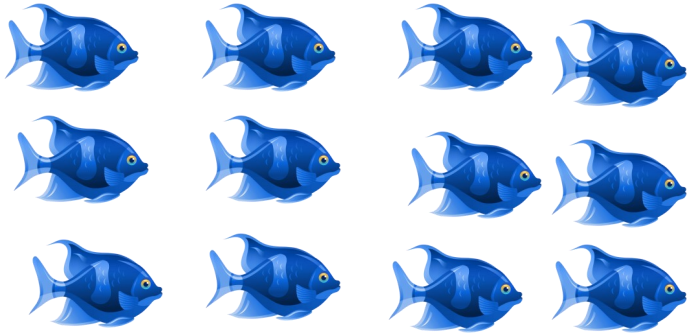

☐ - 6= ☐

Tuesday 30th June 2020

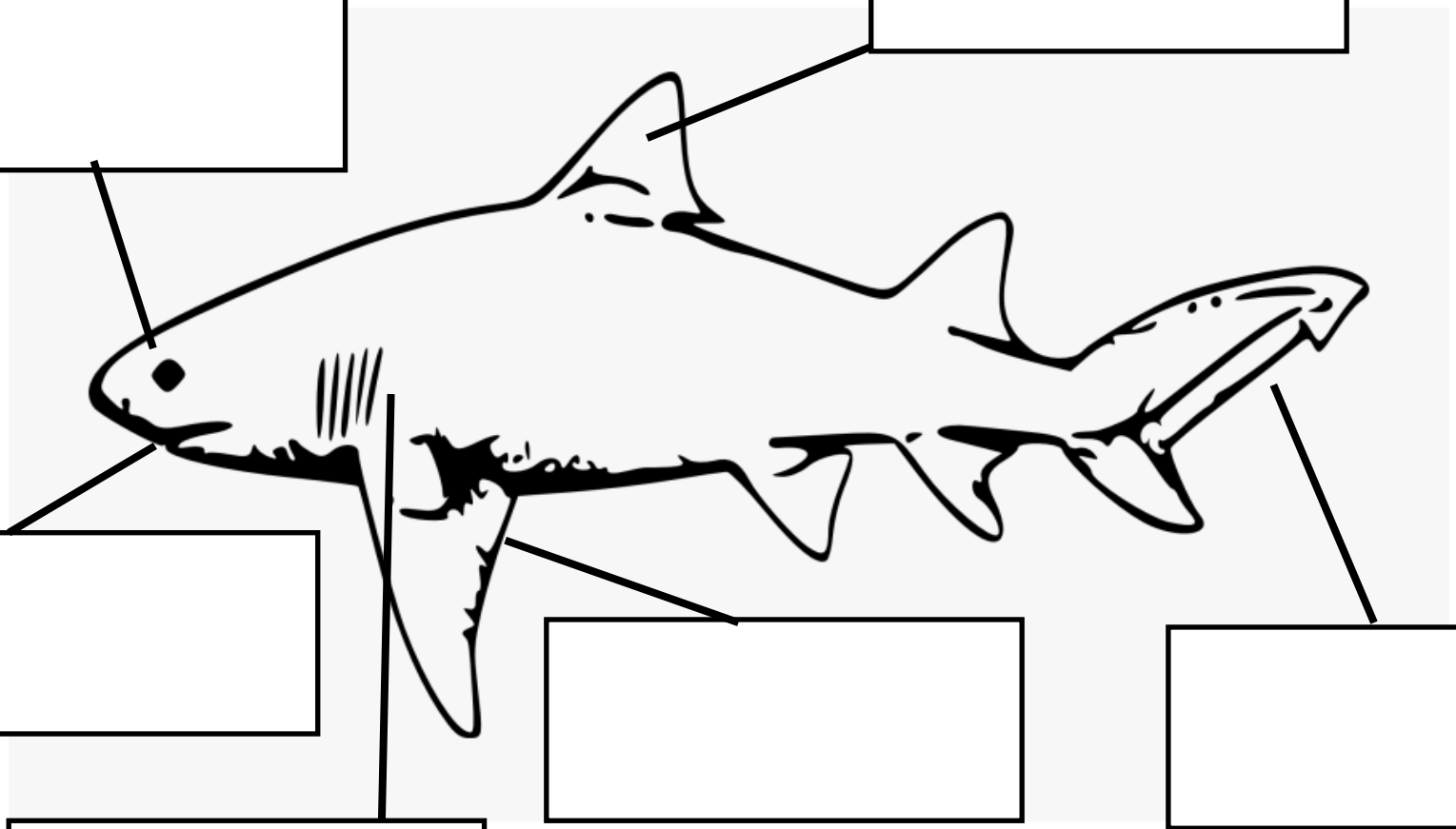

Can you write labels for the different parts of the shark?

Tuesday 30th June 2020

Can you cover the right amount of holes on the Numicon to find the answer to the question?

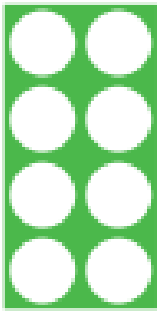

☐ - 2= ☐

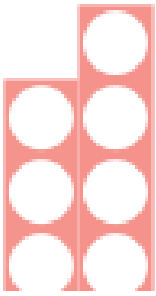

☐ - 3= ☐

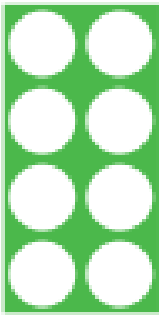

☐ - 4= ☐

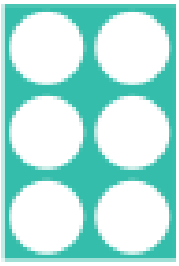

☐ - 2= ☐

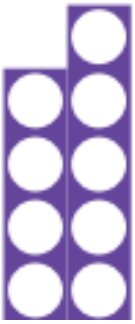

☐ - 5= ☐

Wednesday 1st July 2020

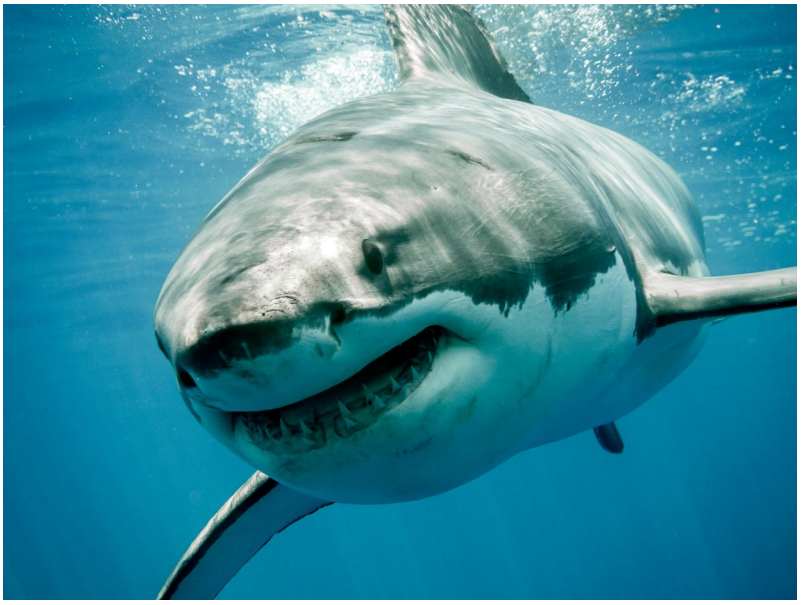

Can you write some sentences of information about a Great White Shark?

Wednesday 1st July 2020

Can you cross out the right number of sharks and write the answer?

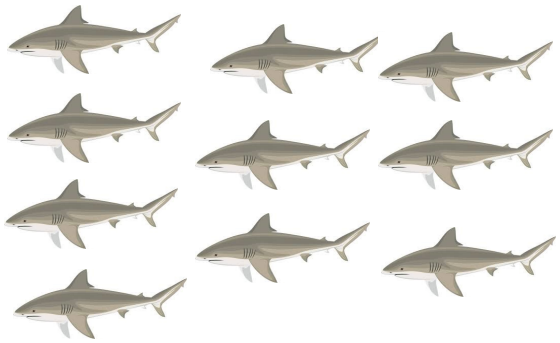

- 5=

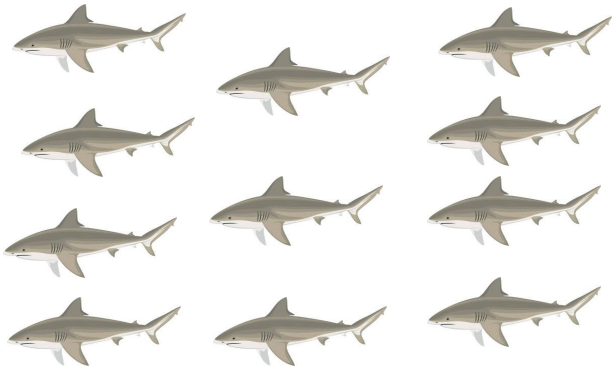

- 4=

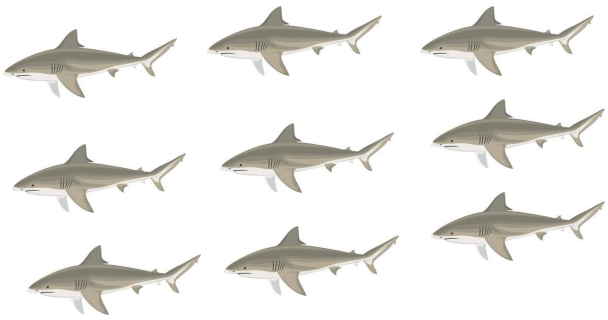

- 5=

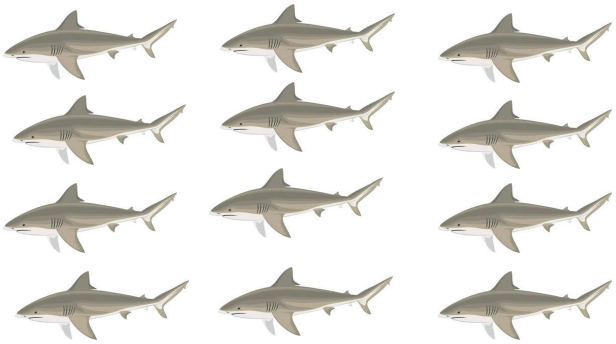

- 6=

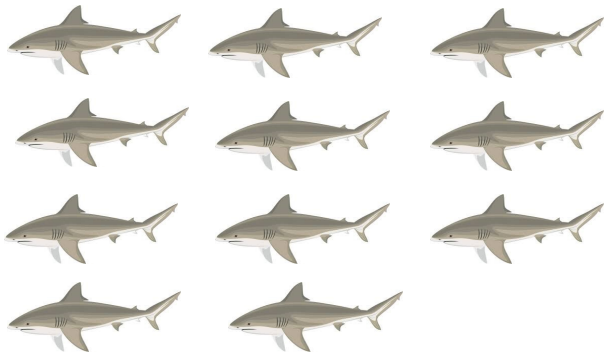

- 6=

Thursday 2nd July 2020

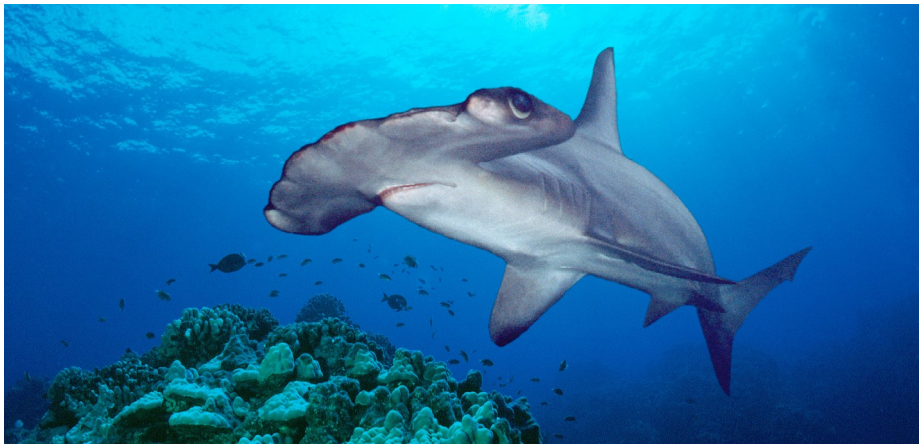

Can you write some sentences of information about a Hammerhead shark?

Thursday 2nd July 2020

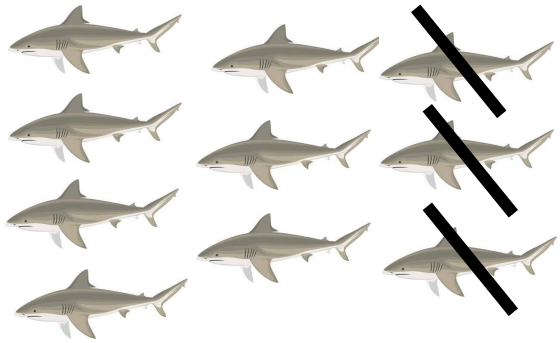

Can you count how many sharks are crossed out and write the answer?

10- ☐ = ☐

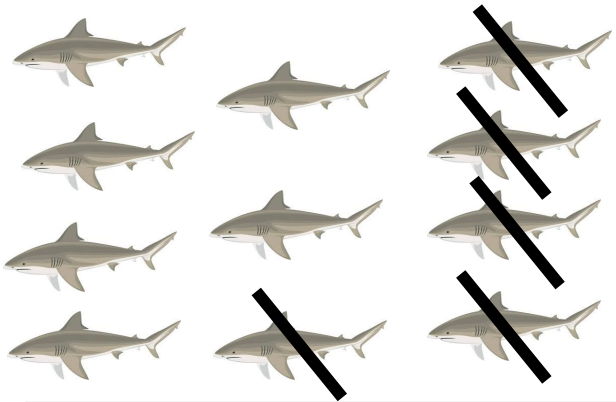

11- ☐ = ☐

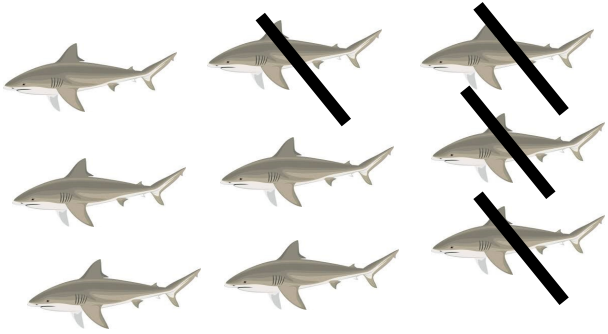

9- ☐ = ☐

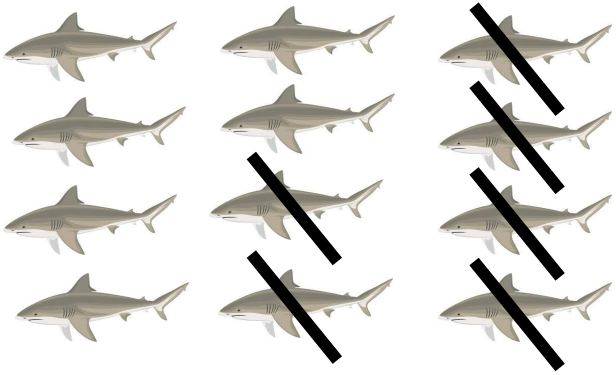

12- ☐ = ☐

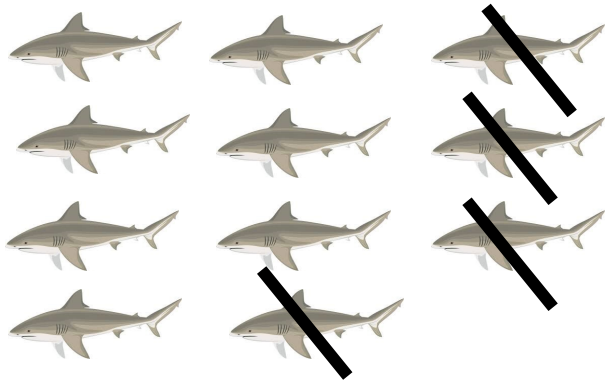

11- ☐ = ☐

Friday 3rd July 2020

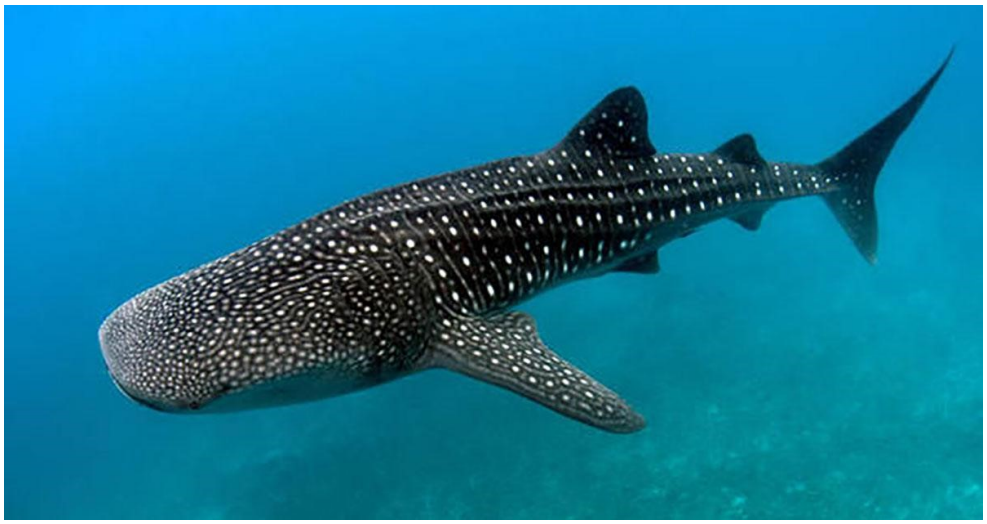

Can you write some sentences of information about a whale shark?

Friday 3rd July 2020

Can you use objects to find the answers to these number sentences?

8 - 5 = ☐

10-7 = ☐

12- 5 = ☐

9-4 = ☐

11-6 = ☐

7 -3 = ☐